math Antics Worksheets

Name:

Date:

Basic Elements of Geometry

PLP 1

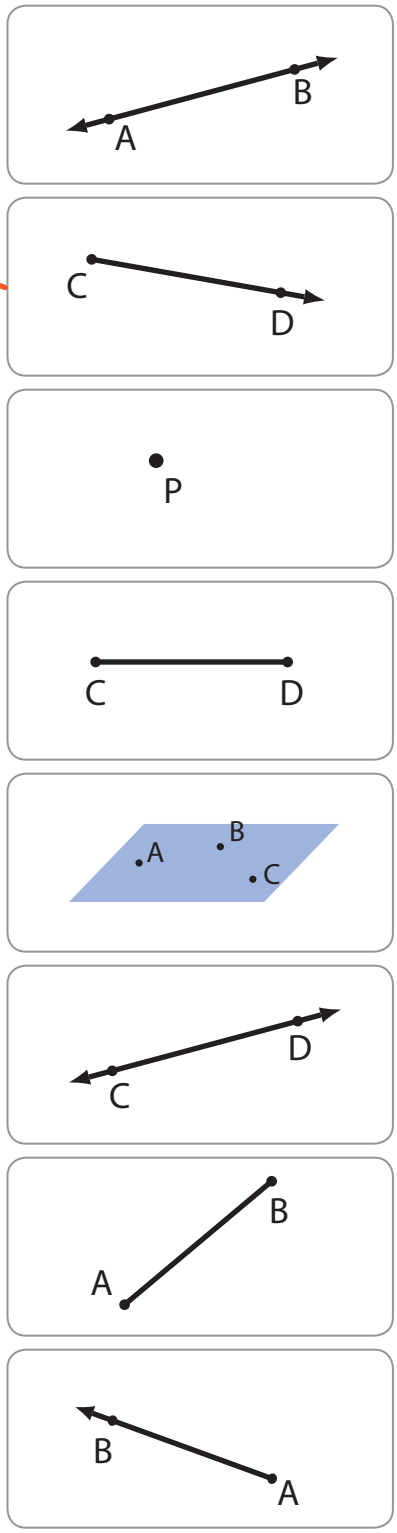

Instructions: Match each basic element of geometry with the correct picture.

1. $\overrightarrow{CD}$
2. Line AB
3. Ray AB
4. $\overline{CD}$
5. Point P
6. Line Segment AB
7. Plane ABC
8. $\overleftrightarrow{CD}$

© 2013 Math Plus Motion, LLC

math Antics Worksheets

Name:

Date:

Basic Elements of Geometry (alternate)

PLP 1

Instructions: Match each basic element of geometry with the correct picture by writing the number in the right box.

1. $\overrightarrow{CD}$
2. Line AB
3. Ray AB
4. $\overline{CD}$
5. Point P
6. Line Segment AB
7. Plane ABC
8. $\overleftrightarrow{CD}$

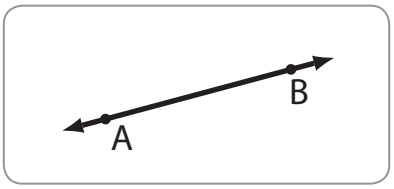

1

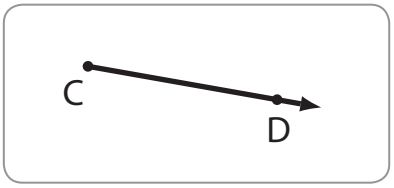

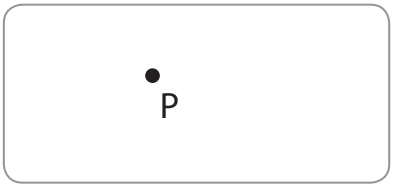

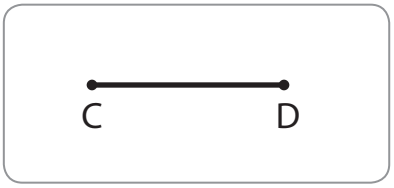

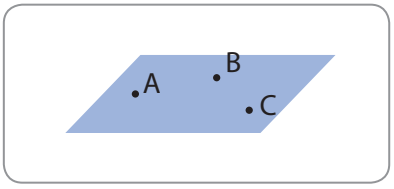

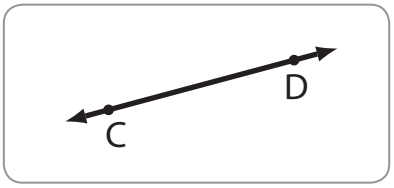

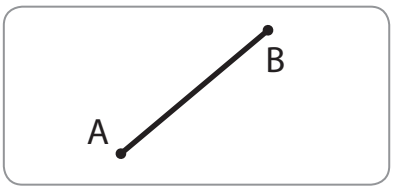

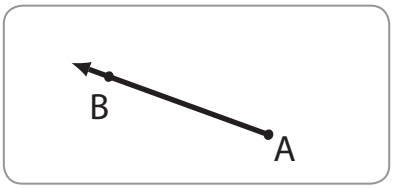

© 2013 Math Plus Motion, LLC