math Antics Worksheets

Name: _____

Date: _____

Units of Time & Parts of a Clock

TT 1

Instructions: Use what you learned in the video to answer these questions. (Some of the questions require basic arthmetic.)

1. How many hours are in one day? _____
2. How many hours are in half a day? _____
3. How many minutes are in one hour? _____
4. How many minutes are in half an hour? _____
5. How many minutes are in one-quarter of an hour? _____
6. How many seconds are in one minute? _____
7. How many hours are in two days? _____
8. How many minutes are in two hours? _____

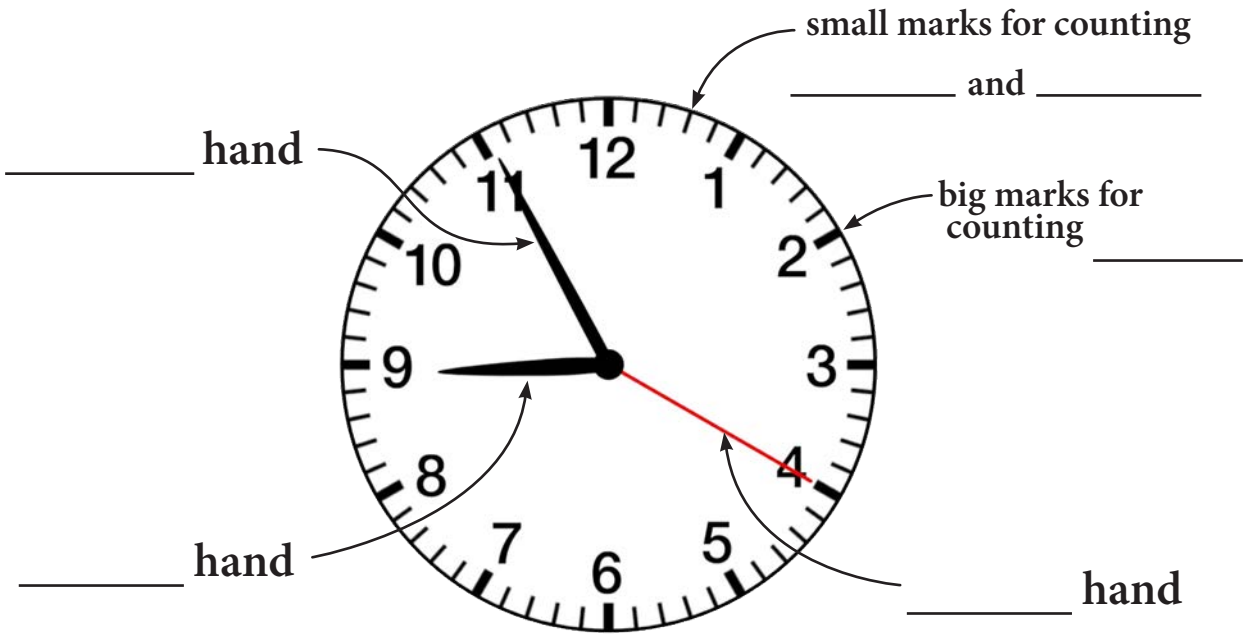

Instructions: Label the parts of the clock.

© 2020 Math Plus Motion, LLC

math Antics Worksheets

Name: _____

Date: _____

Hours & Minutes - Set 1

TT 2

Instructions: Tell what time each clock is showing. (You don't need to say if it's a.m. or p.m.)

1 ____ : ____

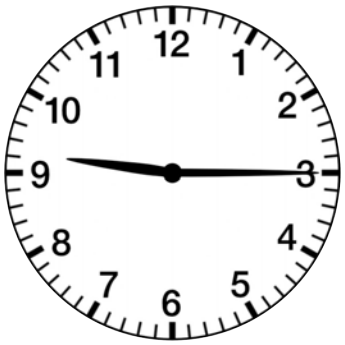

2 ____ : ____

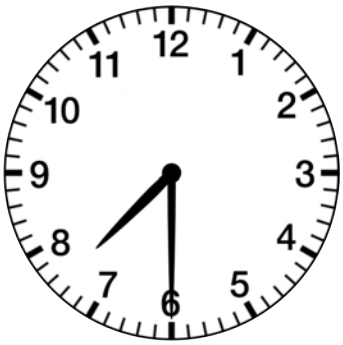

3 ____ : ____

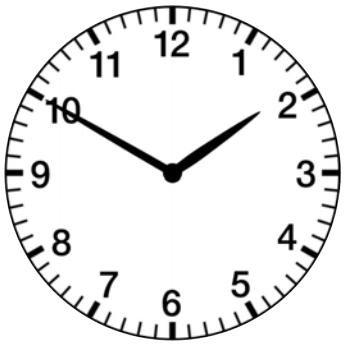

4 ____ : ____

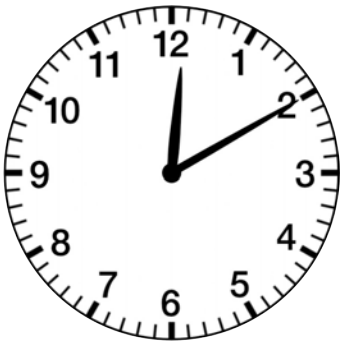

5 ____ : ____

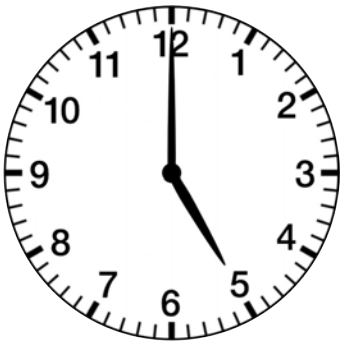

6 ____ : ____

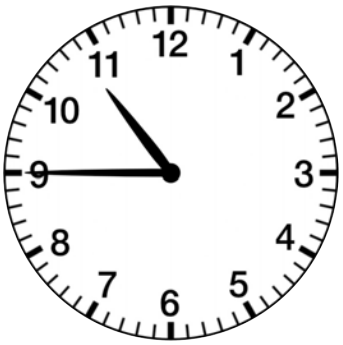

7 ____ : ____

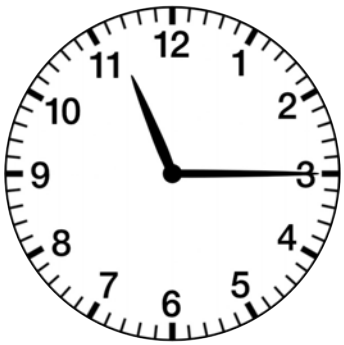

8 ____ : ____

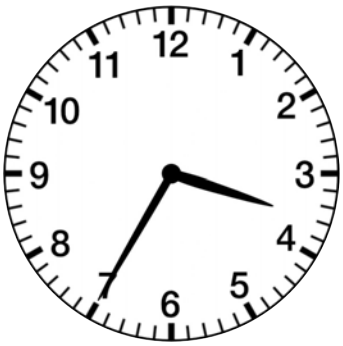

9 ____ : ____

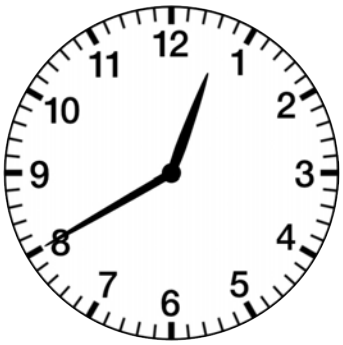

© 2020 Math Plus Motion, LLC

math Antics Worksheets

Name: _____

Date: _____

Hours & Minutes - Set 2

TT 3

Instructions: Tell what time each clock is showing. (You don't need to say if it's a.m. or p.m.)

1 ____ : ____

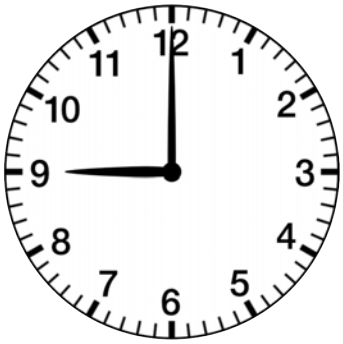

2 ____ : ____

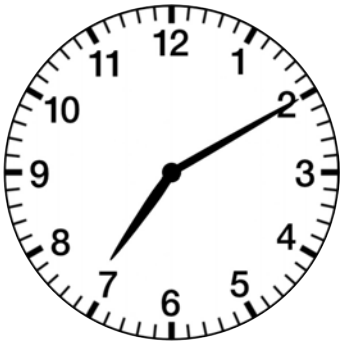

3 ____ : ____

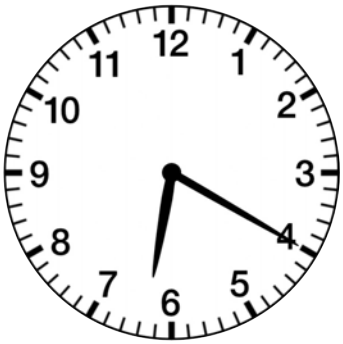

4 ____ : ____

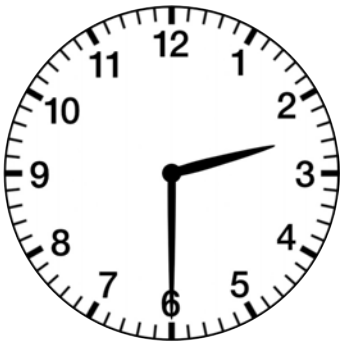

5 ____ : ____

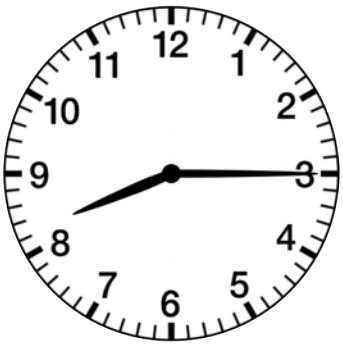

6 ____ : ____

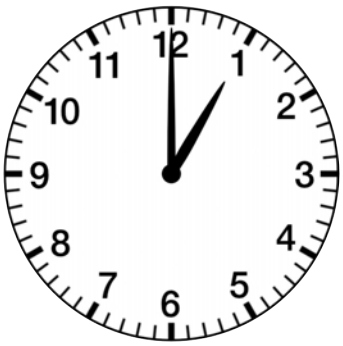

7 ____ : ____

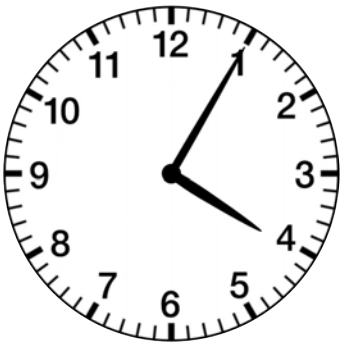

8 ____ : ____

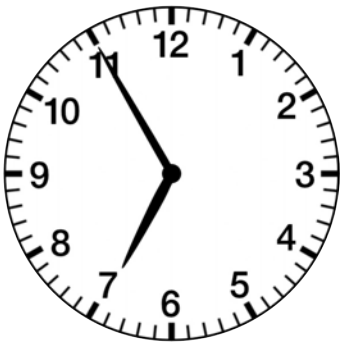

9 ____ : ____

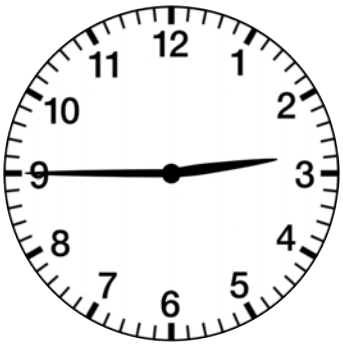

© 2020 Math Plus Motion, LLC

math Antics Worksheets

Name: _____

Date: _____

Hours, Minutes & Seconds - Set 1

TT 4

Instructions: Tell what time each clock is showing. (You don't need to say if it's a.m. or p.m.)

1 ____ : ____ : ____

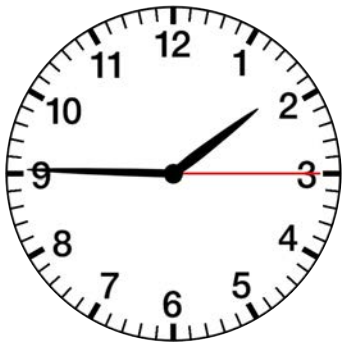

2 ____ : ____ : ____

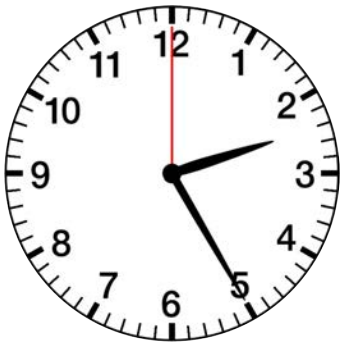

3 ____ : ____ : ____

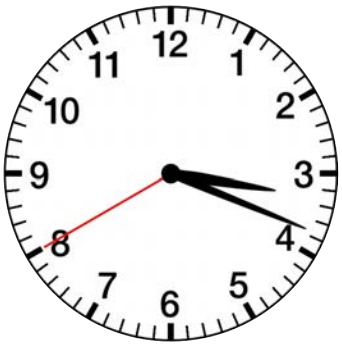

4 ____ : ____ : ____

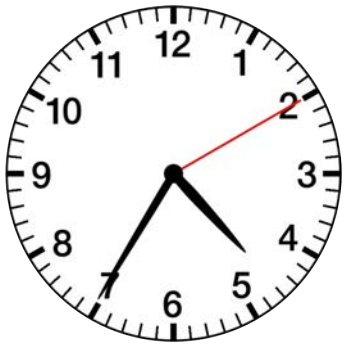

5 ____ : ____ : ____

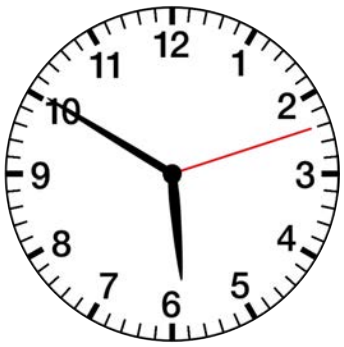

6 ____ : ____ : ____

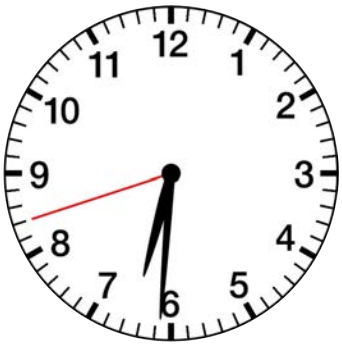

7 ____ : ____ : ____

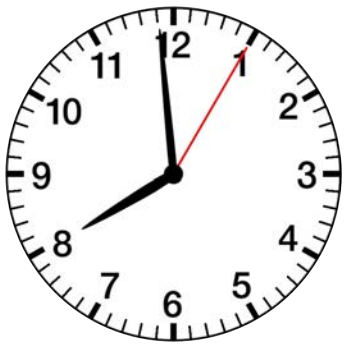

8 ____ : ____ : ____

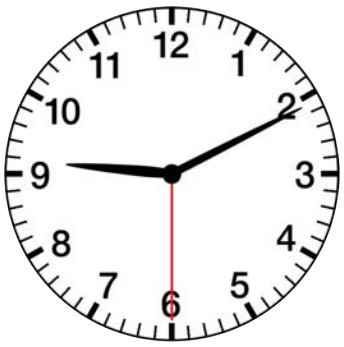

9 ____ : ____ : ____

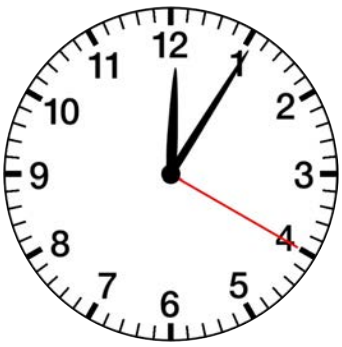

© 2020 Math Plus Motion, LLC

math Antics Worksheets

Name: _____

Date: _____

Hours, Minutes & Seconds - Set 2

TT 5

Instructions: Tell what time each clock is showing. (You don't need to say if it's a.m. or p.m.)

1 ____ : ____ : ____

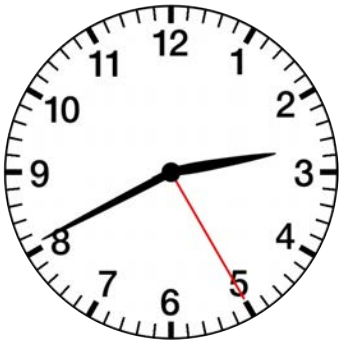

2 ____ : ____ : ____

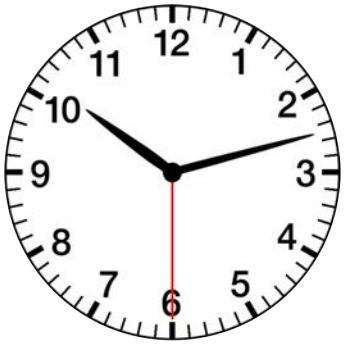

3 ____ : ____ : ____

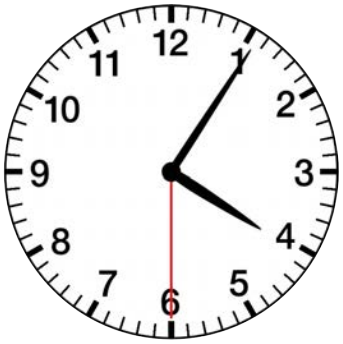

4 ____ : ____ : ____

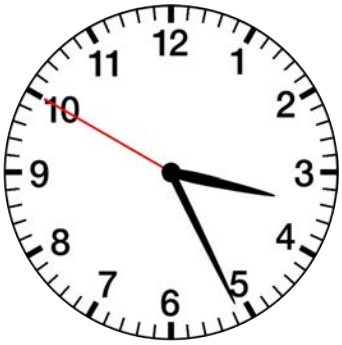

5 ____ : ____ : ____

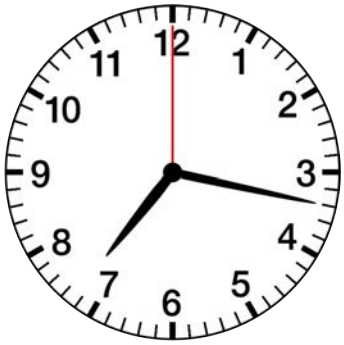

6 ____ : ____ : ____

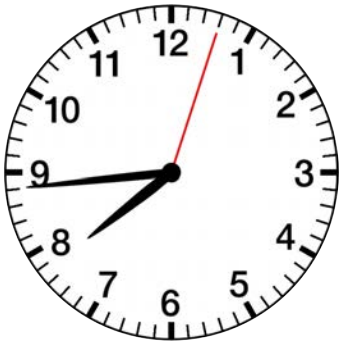

7 ____ : ____ : ____

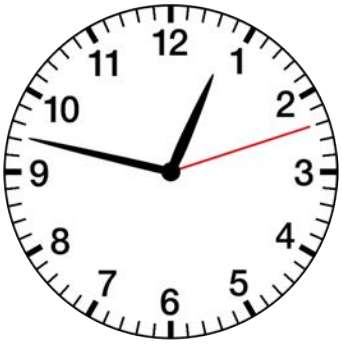

8 ____ : ____ : ____

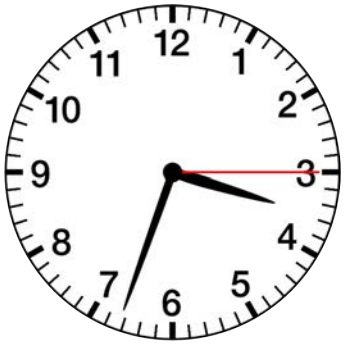

9 ____ : ____ : ____

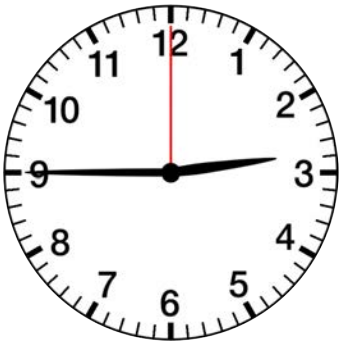

© 2020 Math Plus Motion, LLC

math Antics Worksheets

Name: _____

Date: _____

A.M. or P.M. ?

TT 6

Instructions: Tell what time each clock is showing and use the clues provided to decide if it's A.M. (before noon) or P.M. (after noon).

1

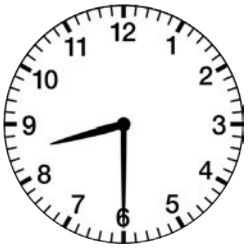

Clue: The school bus is waiting to pick you up.

____ : ____ ☐ a.m. ☐ p.m.

2

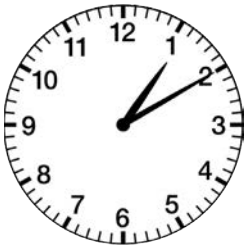

Clue: You just got back from lunch break.

____ : ____ ☐ a.m. ☐ p.m.

3

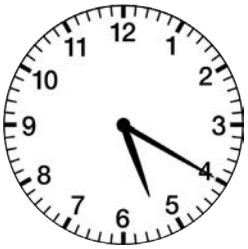

Clue: Traffic jam! Everyone is going home from work.

____ : ____ ☐ a.m. ☐ p.m.

4

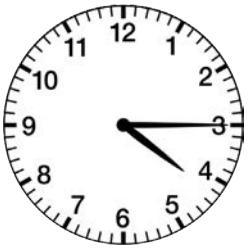

Clue: The house is very quiet. No one is awake yet.

____ : ____ ☐ a.m. ☐ p.m.

5

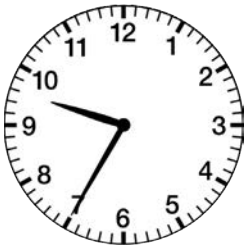

Clue: You're brushing your teeth before bedtime.

____ : ____ ☐ a.m. ☐ p.m.

6

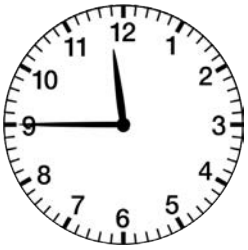

Clue: The sun almost to its highest spot in the sky.

____ : ____ ☐ a.m. ☐ p.m.

© 2020 Math Plus Motion, LLC